**Spiegelungen:** Zeichne das Spiegelbild ins andere Feld

**1**

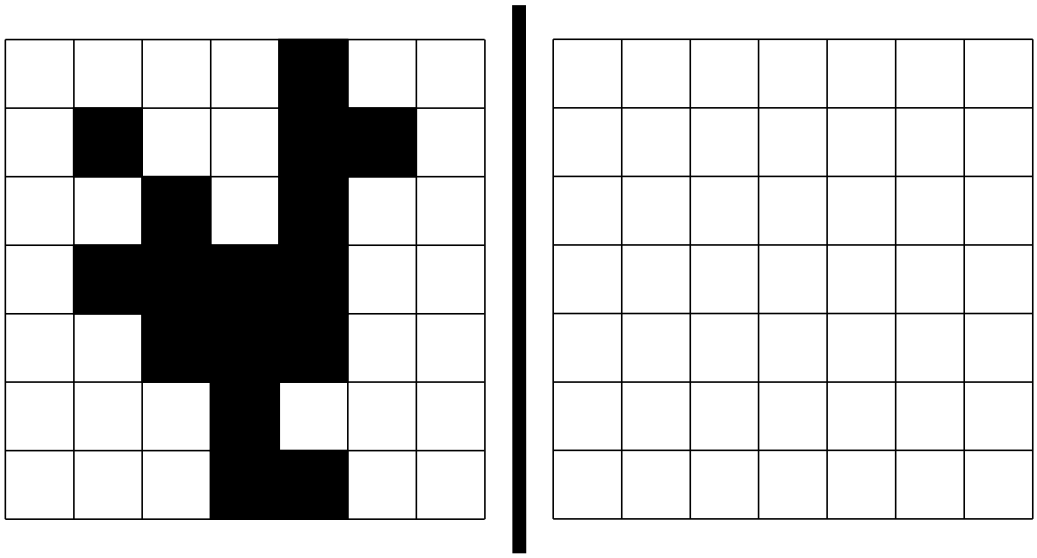

**2**

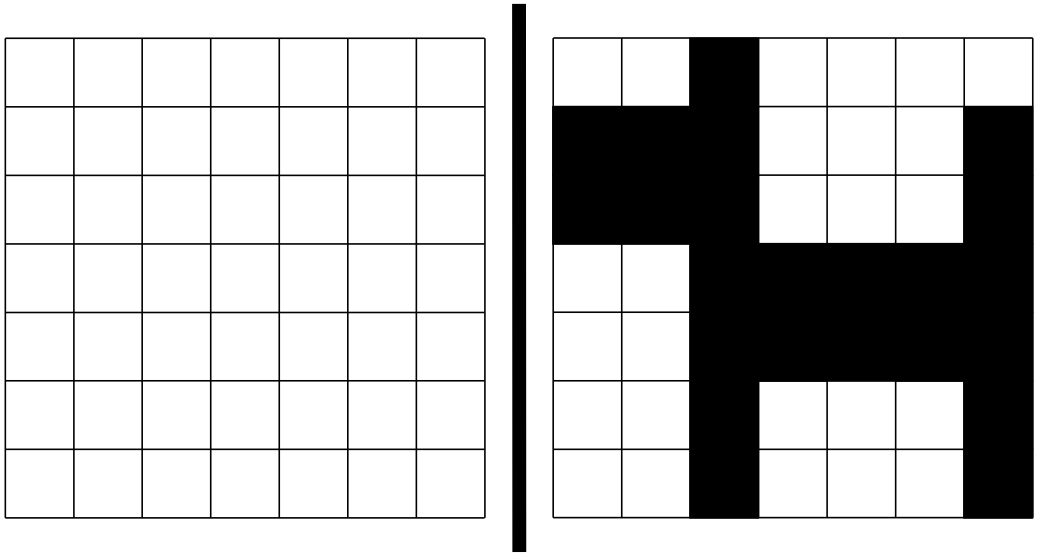

**3**

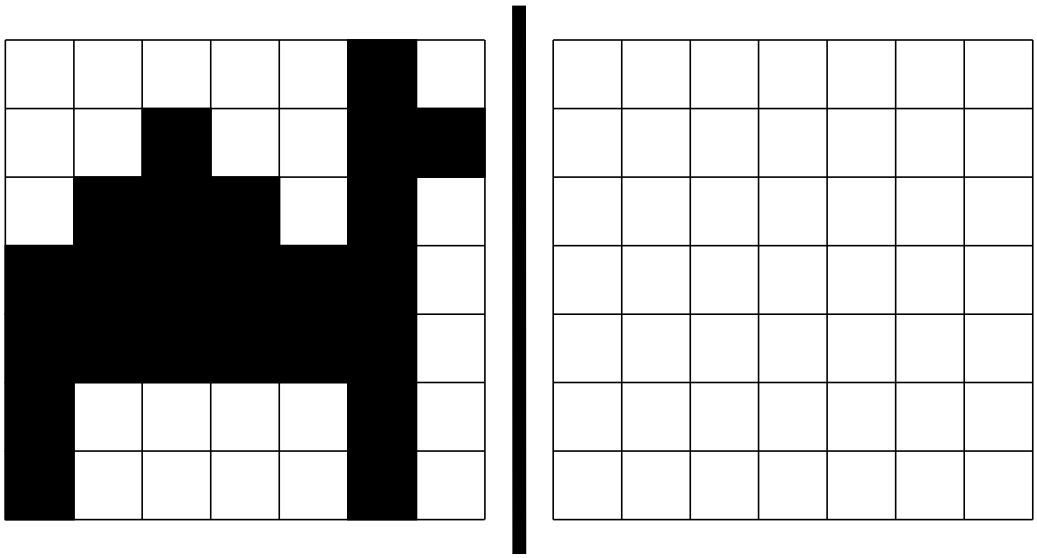

**Spiegelungen:** Zeichne das Spiegelbild ins andere Feld

**1**

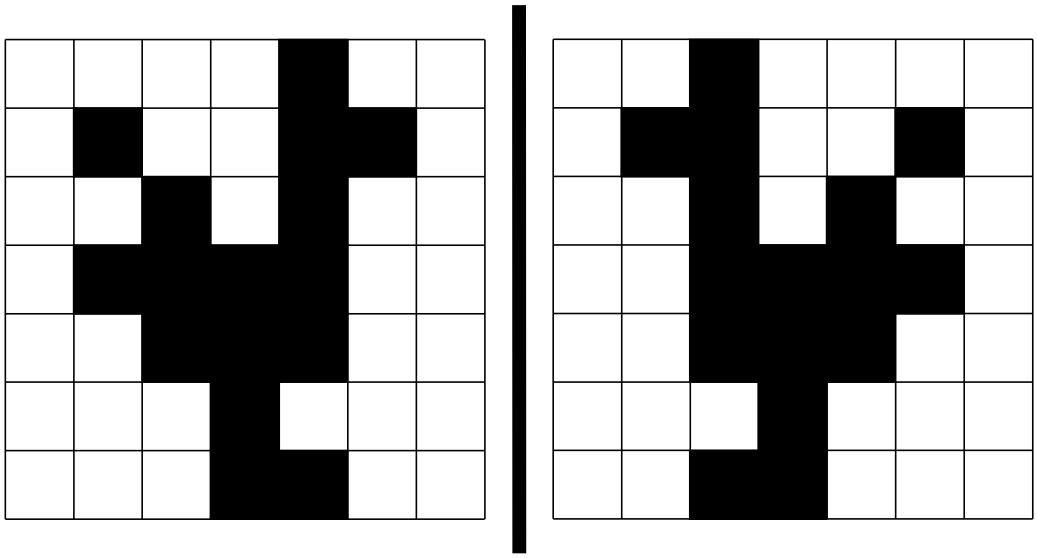

**2**

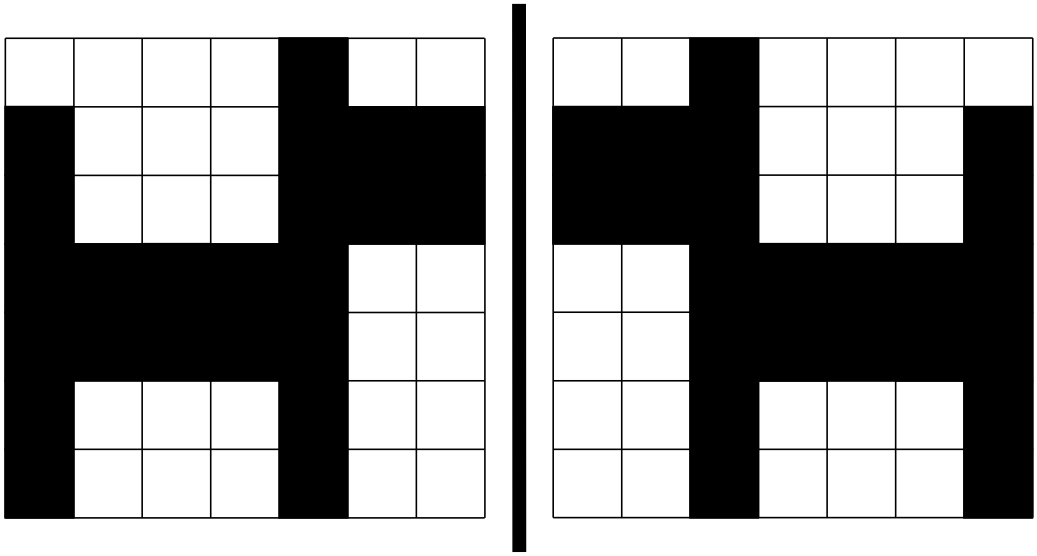

**3**

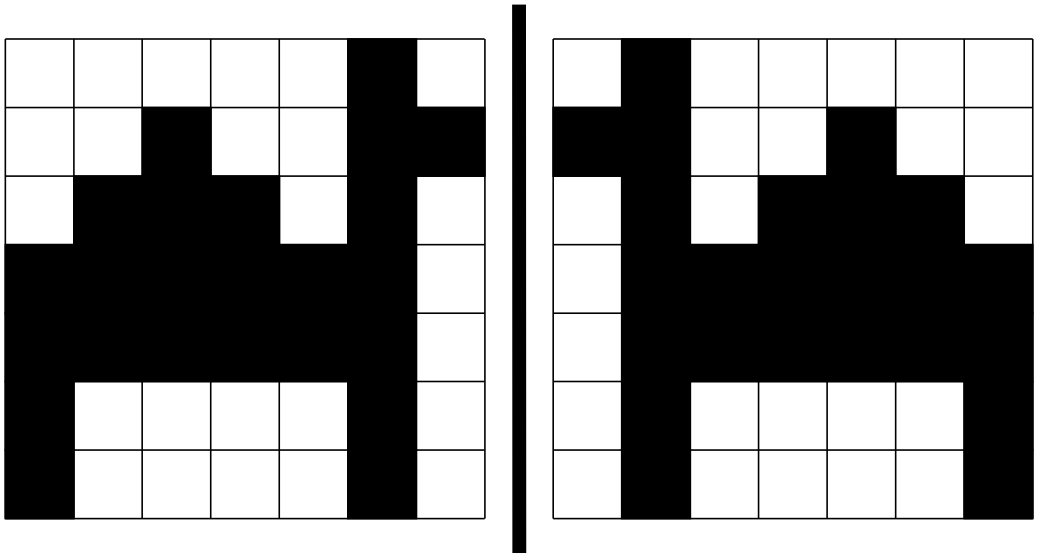

**Spiegelungen:** Zeichne das Spiegelbild ins andere Feld

**1**

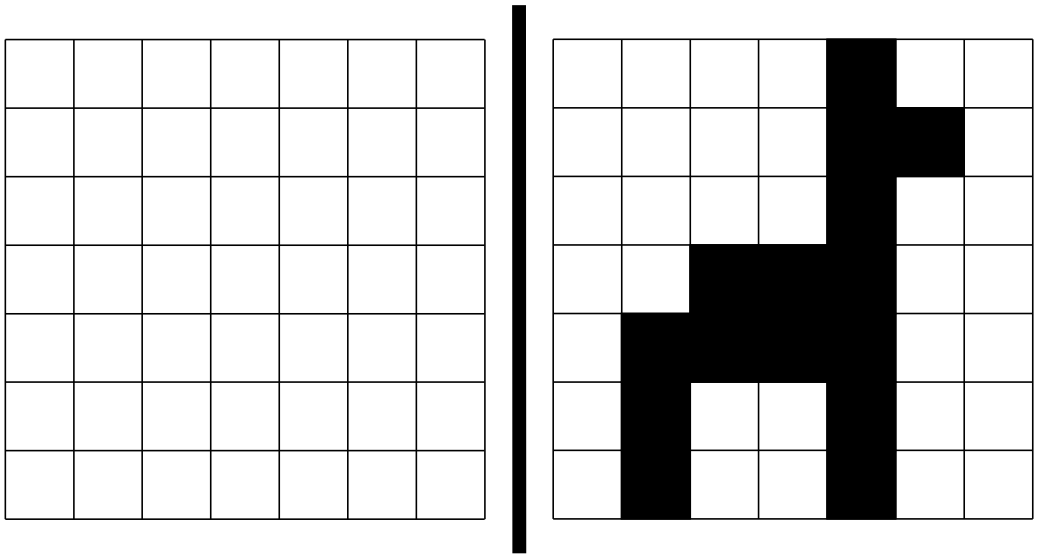

**2**

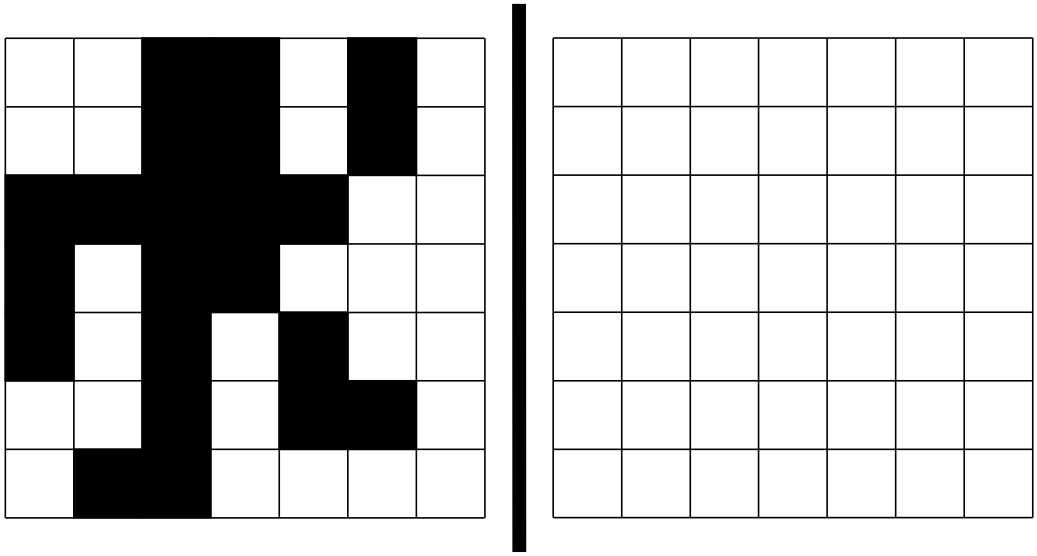

**3**

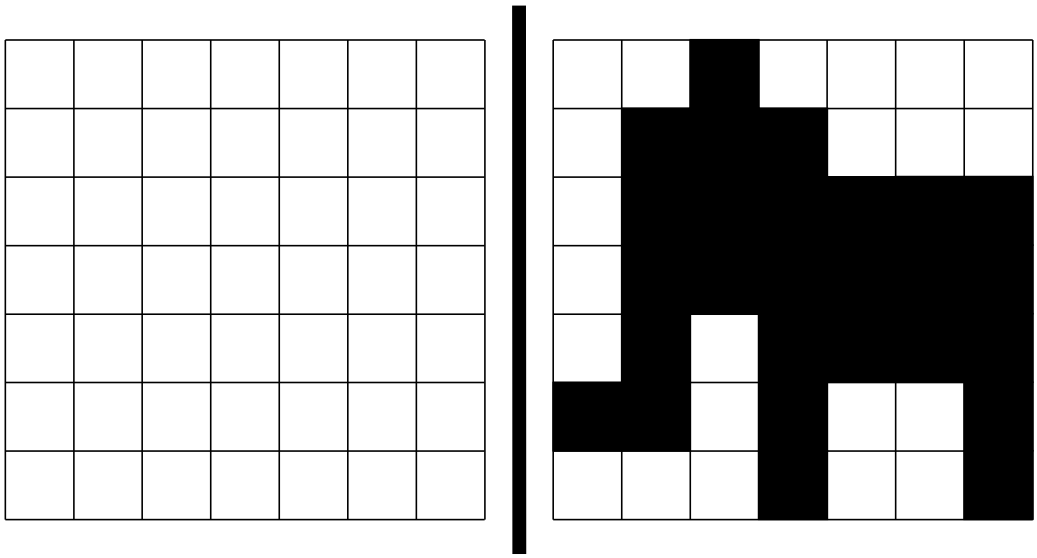

**Spiegelungen:** Zeichne das Spiegelbild ins andere Feld

**1**

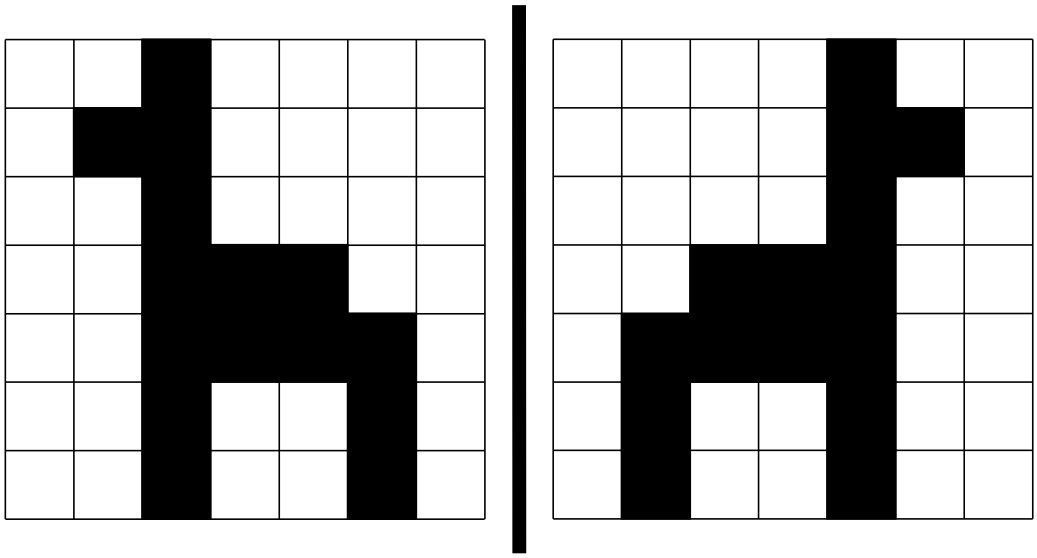

**2**

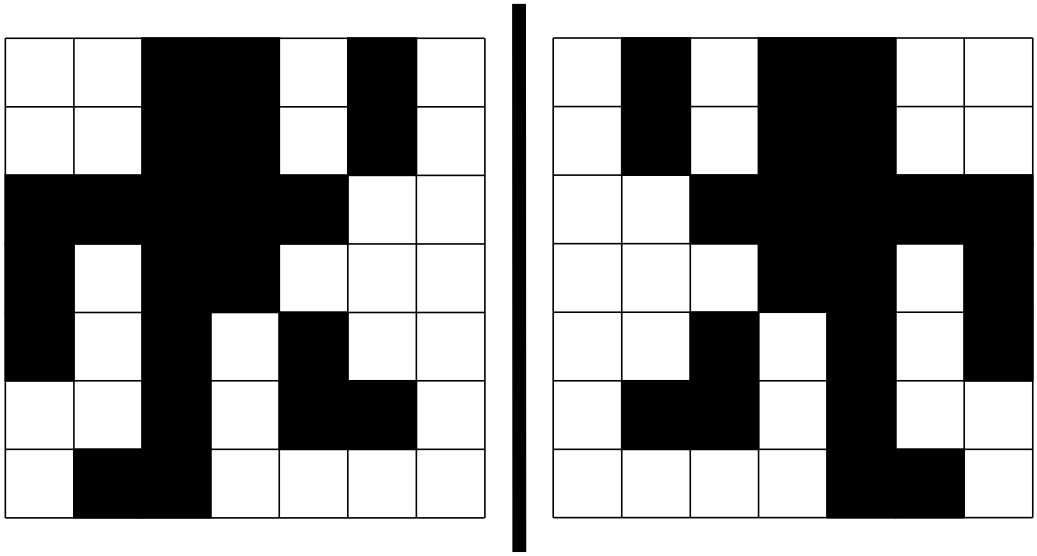

**3**

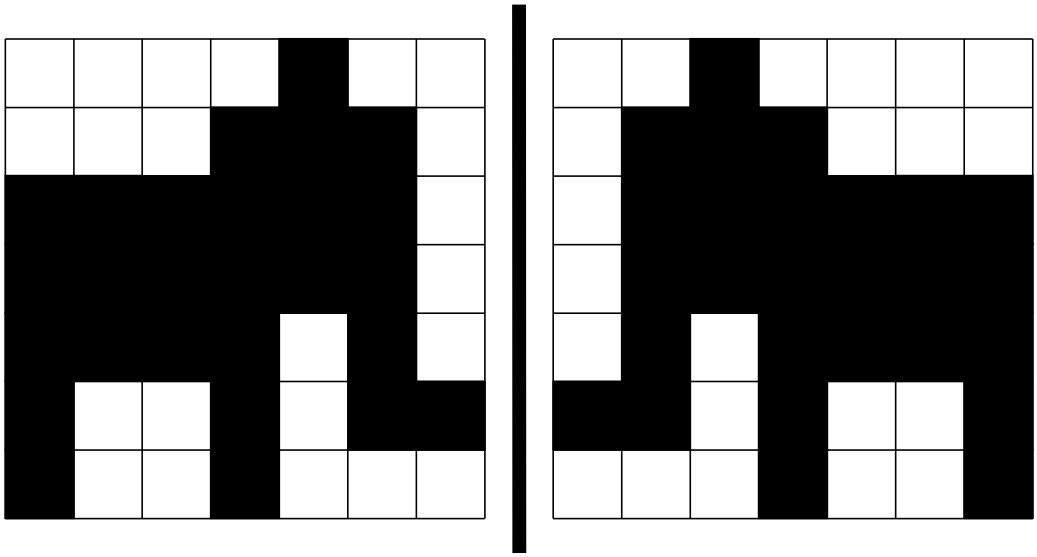